Chinese Dominoes

Use the dominoes to write the addition sentence and answer.

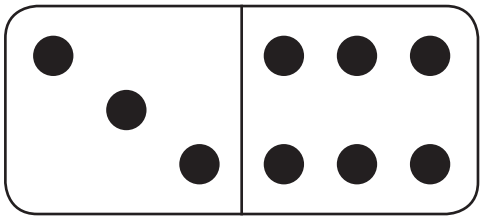

__ + __ = __

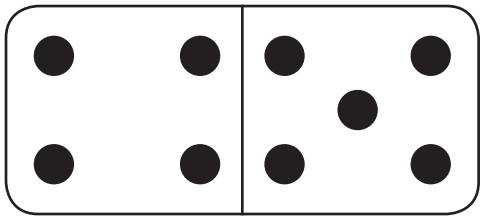

__ + __ = __

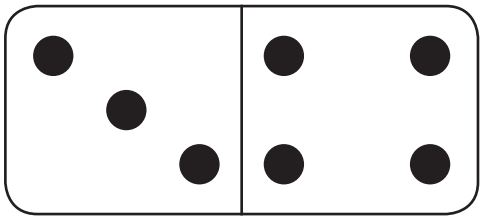

__ + __ = __

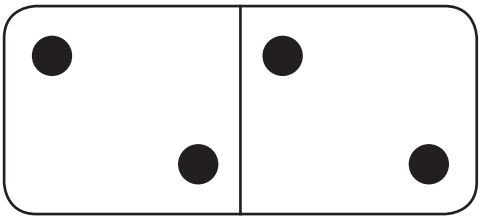

__ + __ = __

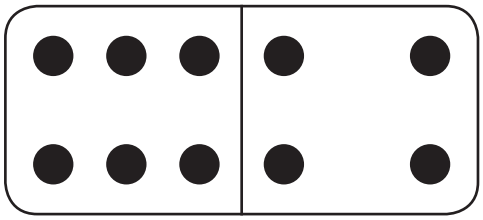

__ + __ = __

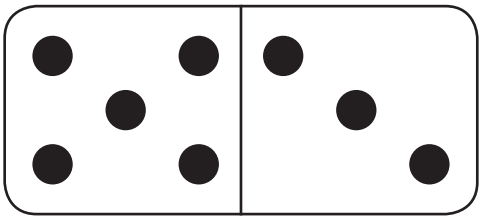

__ + __ = __

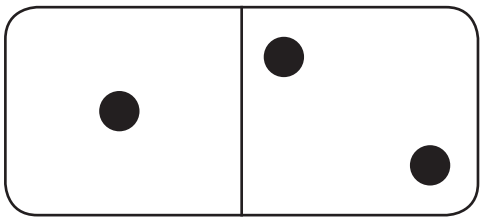

__ + __ = __

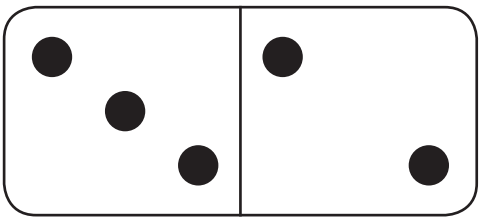

__ + __ = __