Rectangular shapes - area and perimeter

Grade 5 Geometry Worksheet

Find the perimeter and area of each rectangular shape.

1.

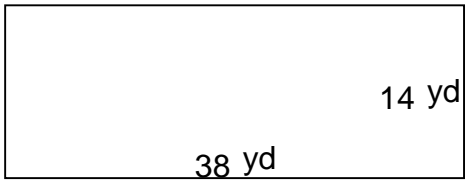

2.

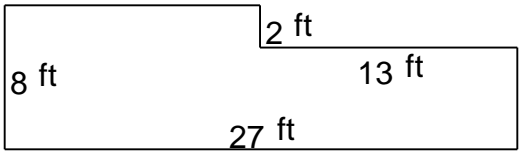

3.

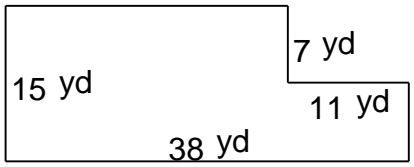

4.

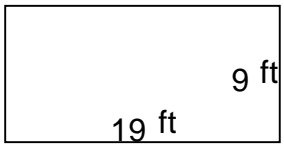

5.

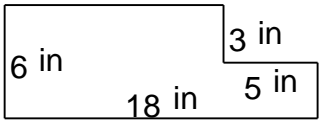

6.

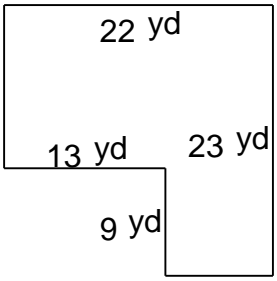

7.

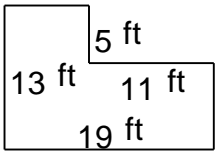

8.

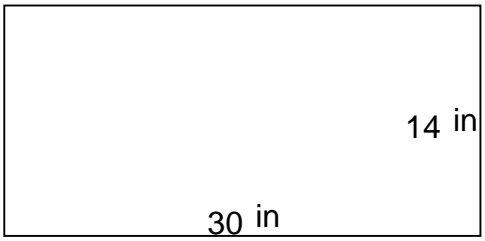

© www.k5learning.com